Graphing Logs Worksheet #1 Name:

1.

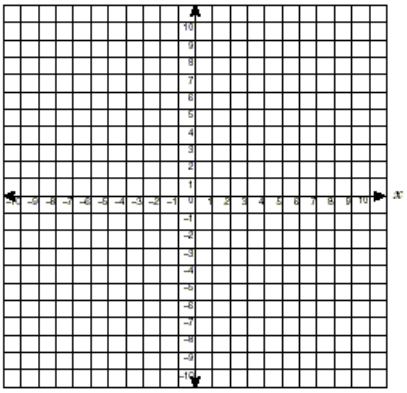

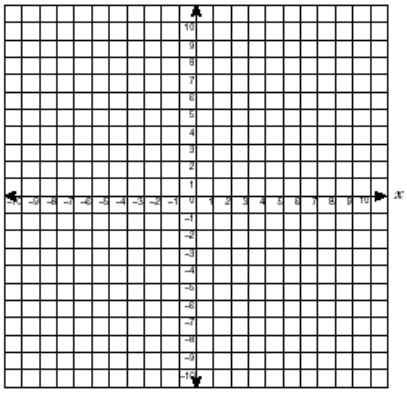

$y = \log_3(x)$

$y = 3^x$

2.

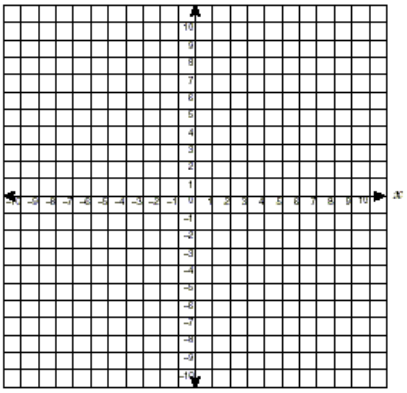

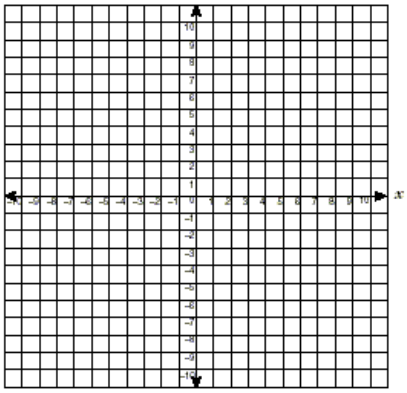

$y = \log_4(x)$

$y = 4^x$

3.

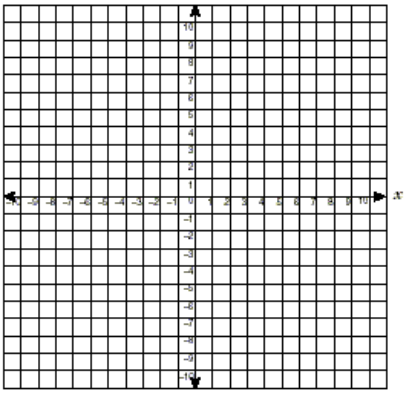

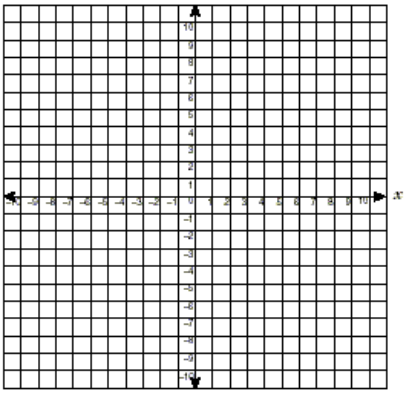

$y = \log_6(x)$

$y = 6^x$

4.

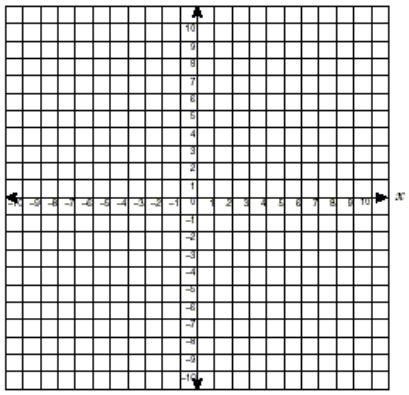

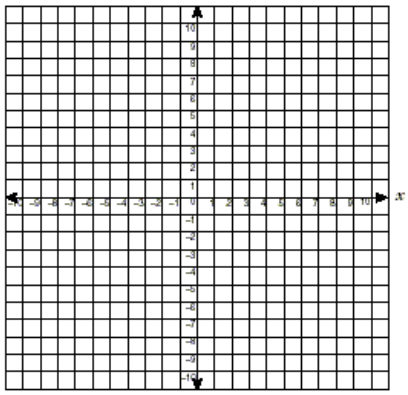

$y = \log_7(x)$

$y = 7^x$

5.

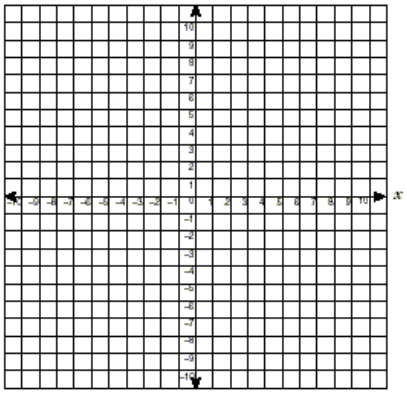

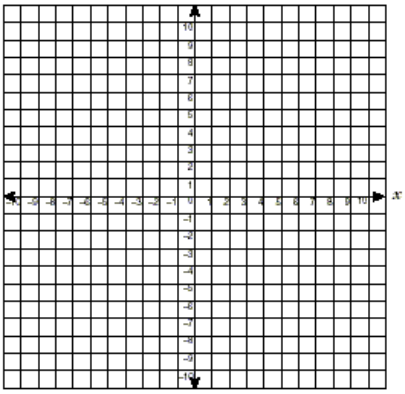

$y = \log_8(x)$

$y = 8^x$